7th Grade Investigation 5

- I can create a histogram.
- I can create a double-line graph.
- I can create a circle graph.

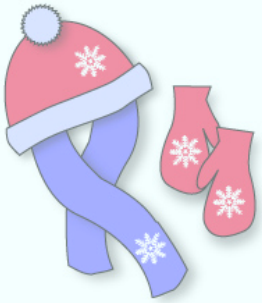

2	1 3 5 6 6 8
3	0 0 2 2 4 5 6 6 8 9
4	0 0 1 1 1 2 3 3 5 7 7 8
5	0 1 1 2 3 5 8

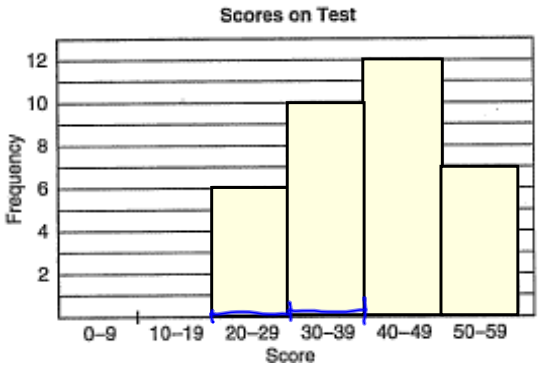

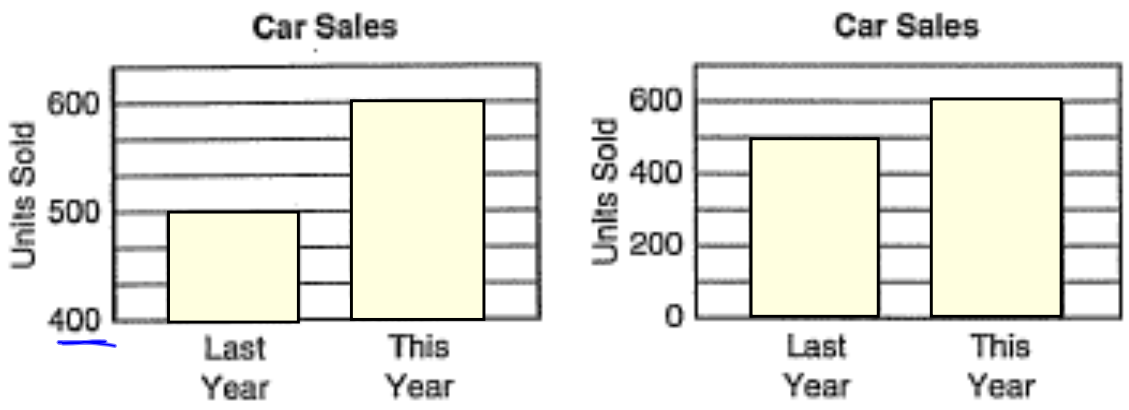

A histogram is a special type of bar graph that displays data in equal-sized intervals.

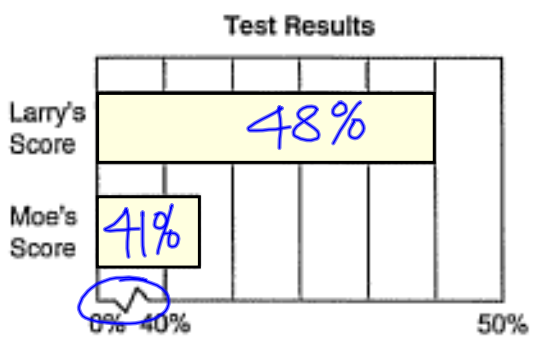

Car Sales
Units Sold
600
500
400
Last Year
This Year
Car Sales
Units Sold
600
400
200
0
Last Year
This Year

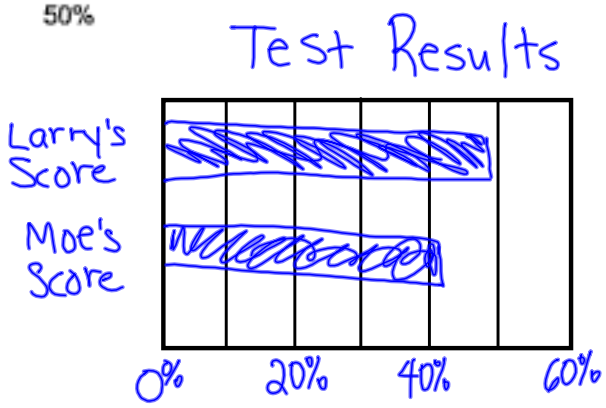

Test Results
Larry's Score
48%
Moe's Score
41%
0%
40%
50%

Test Results
Larry's Score
Moe's Score
0%
20%
40%
60%

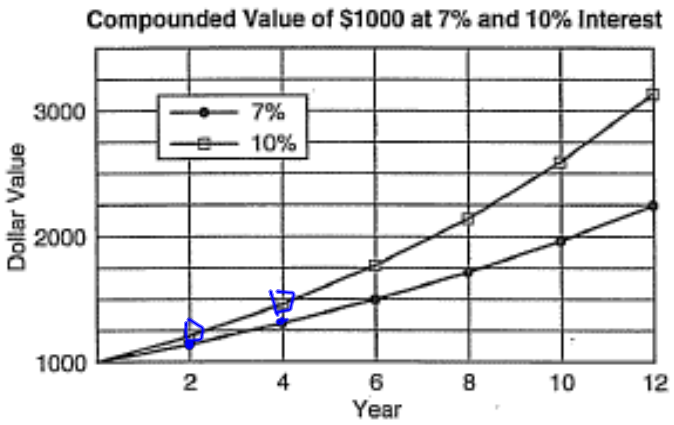

A double-line graph may compare two performances over time.

Stock Values ($)

First Trade Of	XYZ Corp	ZYX Corp
1993	30	30
1994	36	28
1995	34	36
1996	46	40
1997	50	46
1998	50	42

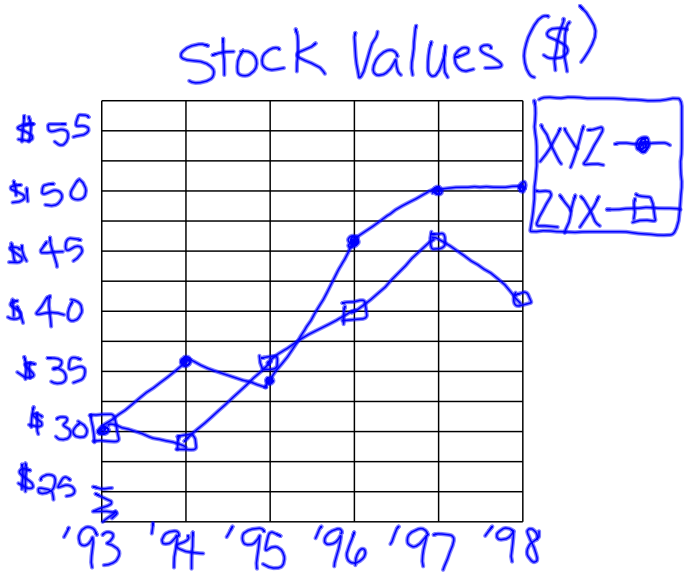

A Circle graph is commonly used to show percents of a whole.

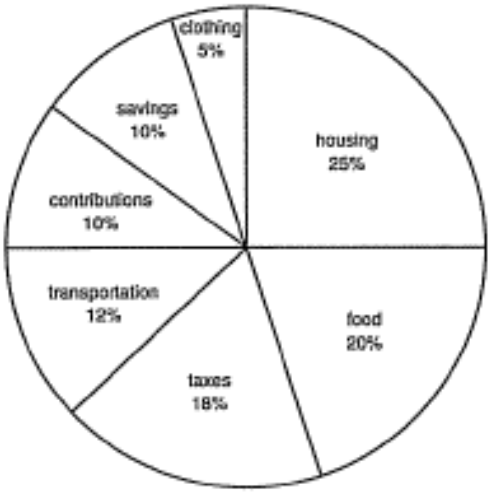

Activity	% of Day	
School	25%	90°
Recreation	10%	36°
Traveling	5%	18°
Homework	10%	36°
Eating	5%	18°
Sleeping	40%	144°
Other	5%	18°

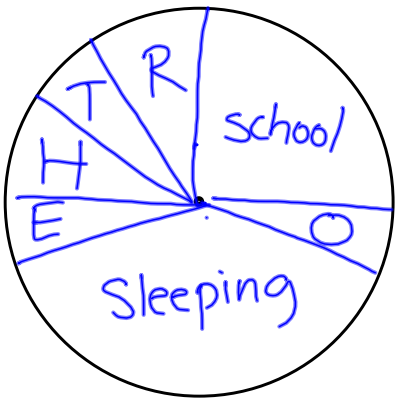

Teri's Day

Assignment:

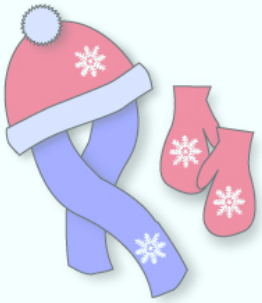

Graphing Sheet....

Can you guess what it is?
What do you think it means?

I'll let you know tomorrow

J (-3,-8)

Assignment:

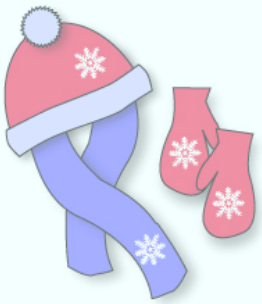

pg. 349 Extensions A and B